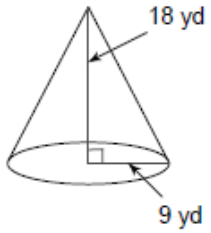

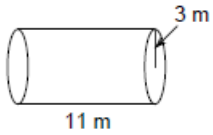

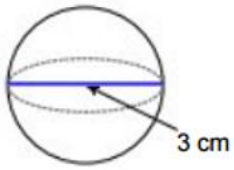

Find the volume:

What is the dialation for the following shape?

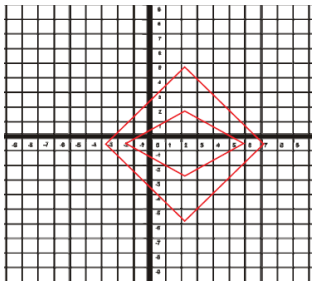

What is the scale factor of the dilation (with center at the origin) if point W (5, 2) becomes W′ (15, 6)?

reflection across the x-axis

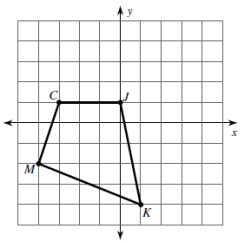

translation: 4 units right and 1 unit down

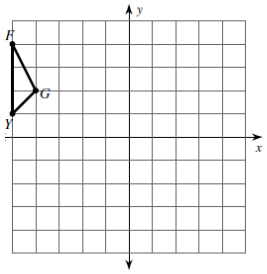

rotation 90° counterclockwise about the origin

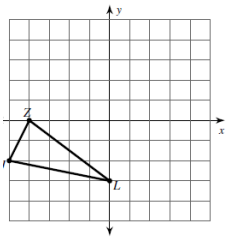

Solve for X

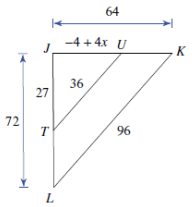

20)

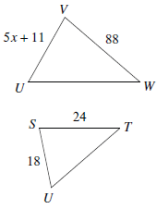

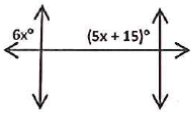

16.

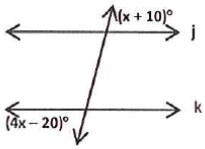